NAME _____ DATE _____

FOUNDATION OF MULTIPLICATION/DIVISION

Use manipulation to create equal groups.

Examples:

a) Circle groups of two apples.

Solution:

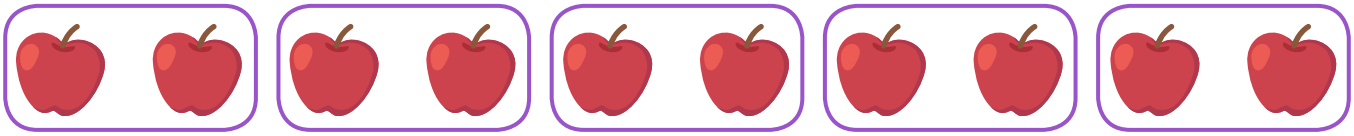

There are 5 groups of two apples.

---

b) Re - draw the twelve oranges into 4 equal groups.

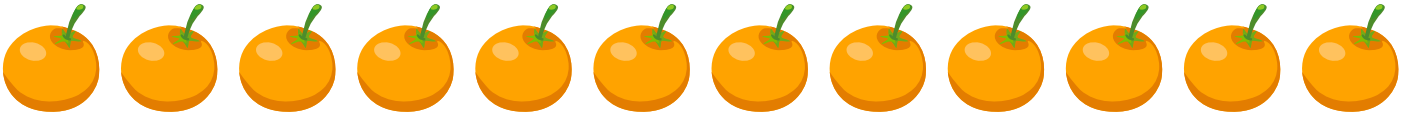

Solution:

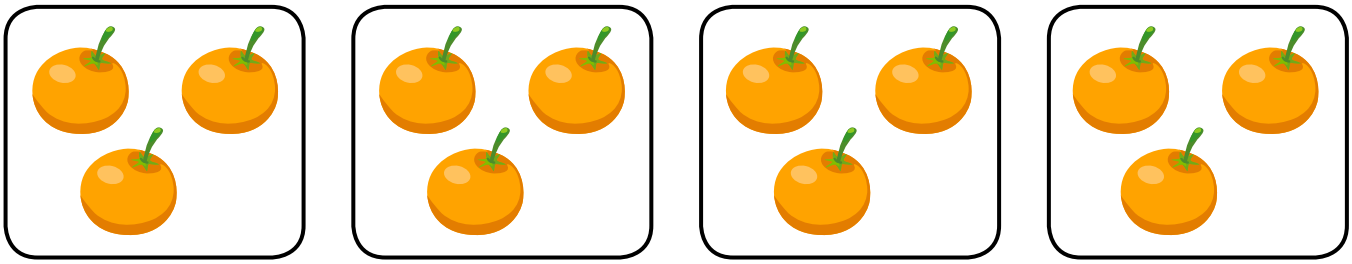

4 groups of 3 oranges.

---

1) Circle groups of three balls.

Solution:

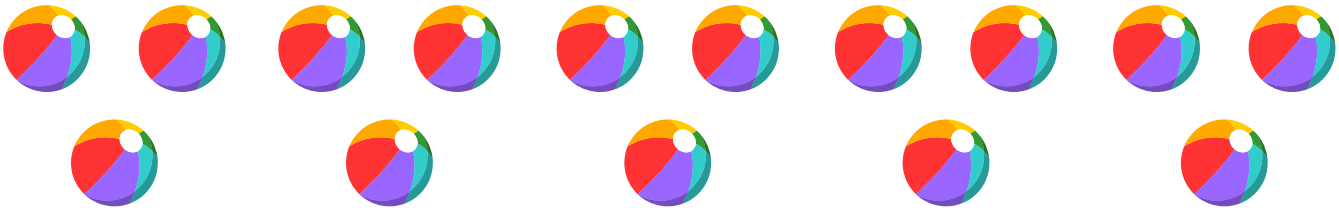

There are ___ groups of three balls.

edubuzzkids.com © 2015. All Rights Reserved.